Mount Litera Zee School, Hajipur|Sonpur

Worksheet- 2

Grade – 1 **Sub - English**

Write all the answers in your English copy.

Lesson – 1 Title- Three little pigs.

Q1. What did the big wolf say to the pigs ?

Q2. Where did Sonu live ?

Q3. How many pigs were there in the story ? What were their names ?

Q4. What happens in the end ?

Q5. Was the wolf good or bad ?

Q6. Fill in the blanks with correct words

1. The lion is a _____ animal .(wild / pet)
2. The Sonu and Monu ran to _____ house. (Wolf's/ Gonu's)

Q7. Write the meaning of the keywords.

1. Sticks 2. Straw 3. Blow 4. Together 5. Wolf

Q8. Write the Opposite

1. Big 2. Happy 3. Down 4. Good

Q9. Write some farm , water animals name.

Q10. Write the different sounds of the animal

1. Dog 2. Cow 3. Sheep

POTENTIAL ESTINTUS
Mount Litera
Zee School

Mount Litera Zee School, Hajipur|Sonpur

Worksheet- 2

Grade – 1 **Sub – Hindi**

हस्तलेख लिखें (**Handwriting per day 1page)**

१. कोष्ठक में दिए गए विकल्पों में से गलत विकल्प पर ☐ लगाएँ:-

(क) इस झूले पर मैं (खेलूँगा / झूलूँगा) |

(ख) झूला झूल रही है (डाली / काली) |

(ग) (कल / चल)दिल्ली , ले चल कलकत्ता |

(घ) (बरस /तरस) रहा है रिमझिम -रिमझिम |

२.नीचे दिए गए प्रश्न का उत्तर एक शब्द में लिखें :-

(क) अम्मा आज क्या लगा दे ?

(ख) बालक किसे छू लेगा ?

(ग) क्या तुम झूला झूलना चाहते हो ?

(घ) तुम झूला क्यों झूलना चाहते हो ?

(ङ) रिमझिम -रिमझिम क्या बरसता है?

(च) झूला तुम्हें कौन -कौन सी जगह ले जाएगा ?

Mount Litera
Zee School

Mount Litera Zee School, Hajipur|Sonpur

Worksheet- 2

Grade – 1 **Sub – EVS**

Chapter 1: My Family

Q.1 Fill the missing letters.

m__ther _____	g__andp__ _____
fa__her _____	__ran__ma _____
__ist__r _____	br__the__ _____

Q.2 What is a small family?

Q.3 What is joint family?

Q.4 Why is your family important to you?

Q.5 List any five activities that you enjoy to do with your family.

Q.6 What kind of family is your?

Q.7

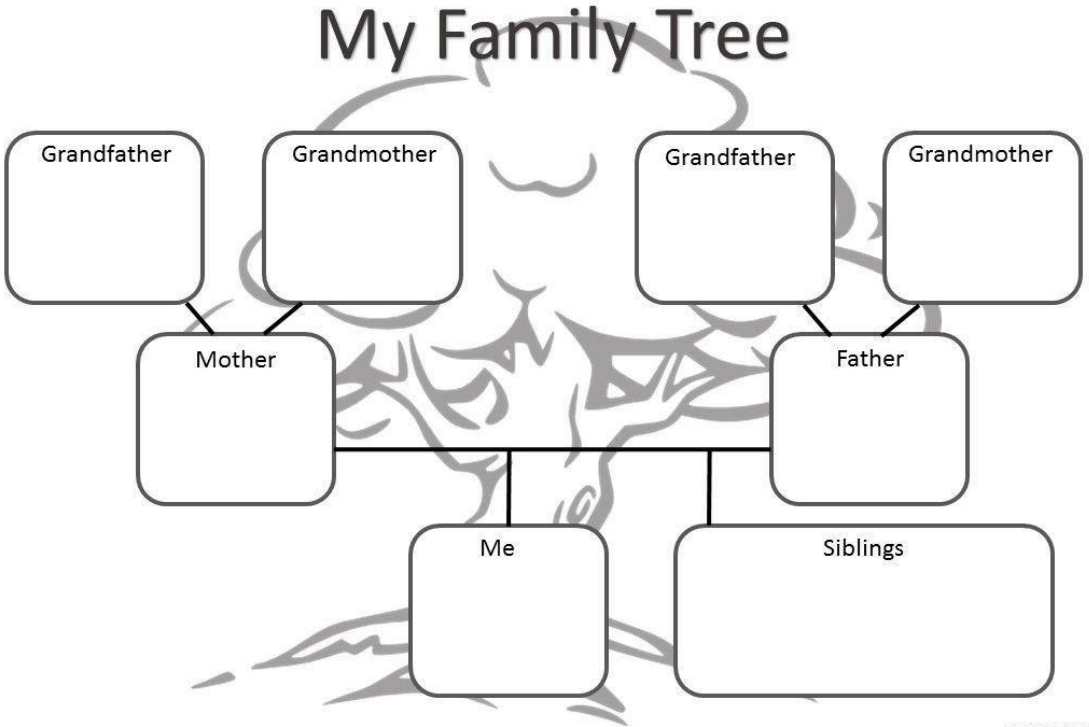

Make a family tree.

Q.8

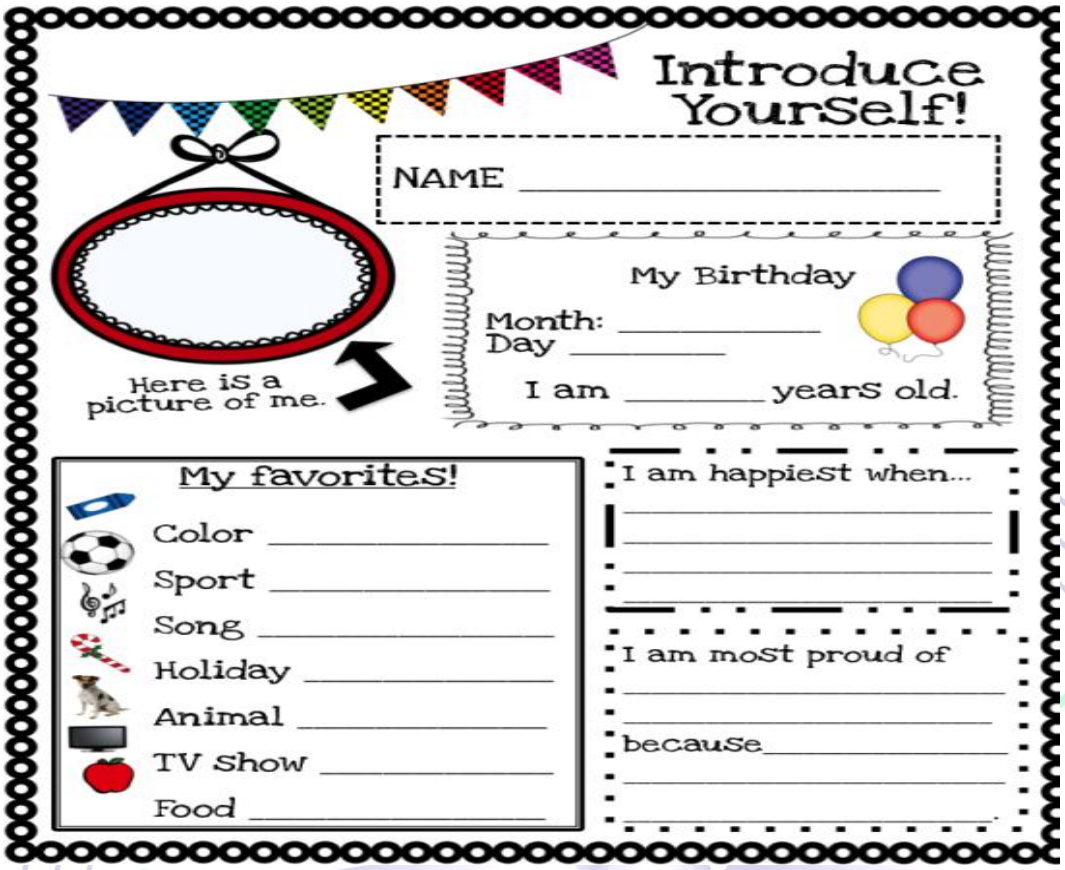

Q.9 Write one hobby of your each family member.

Q.10 Learn the poem.

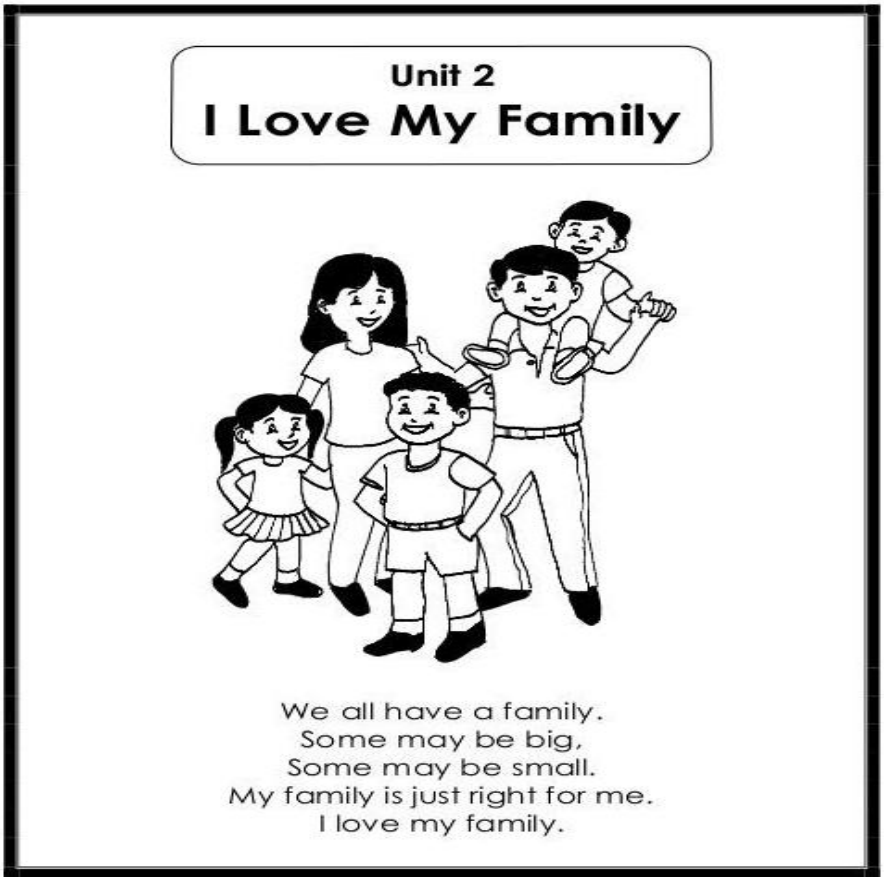

Unit 2

I Love My Family

We all have a family.
Some may be big,
Some may be small.
My family is just right for me.
I love my family.

Mount Litera Zee School, Hajipur|Sonpur

Worksheet- 2

Grade – 1 **Sub – Mathematics**

Q. Write and learn table 2 to 10 everyday.

Chapter:1 Shapes Around Us

Q.1 Draw the shapes.

Triangle, rectangle, square, circle, cone, cylinder, semi-circle.

Q.2

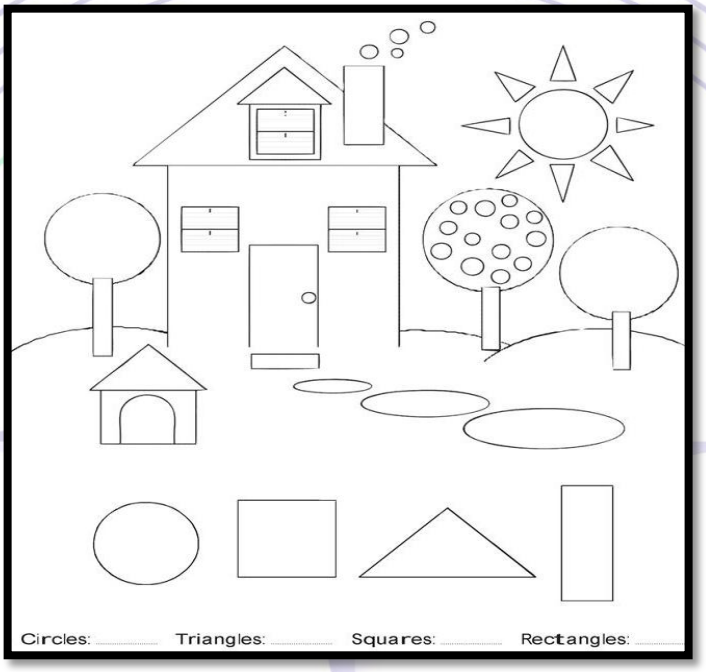

How many shapes can you count in the picture below? Write your answers in the shape name below then colour the picture.

Q.3 Which shape have four equal sides?

Q.4 Which shape have no corner?

Q.5 Name the shape that have three corners.

Q.6 Give one-one example of each.

Square Triangle Rectangle Circle Cone Semi-circle

Q.7

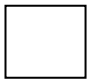

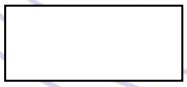

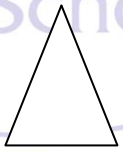

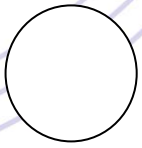

Name the shapes.

Q.8

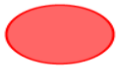

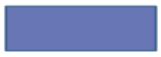

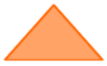

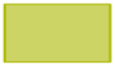

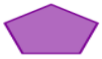

Match them.

Square

Triangle

Rectangle

Circle

Pentagon

Q.9

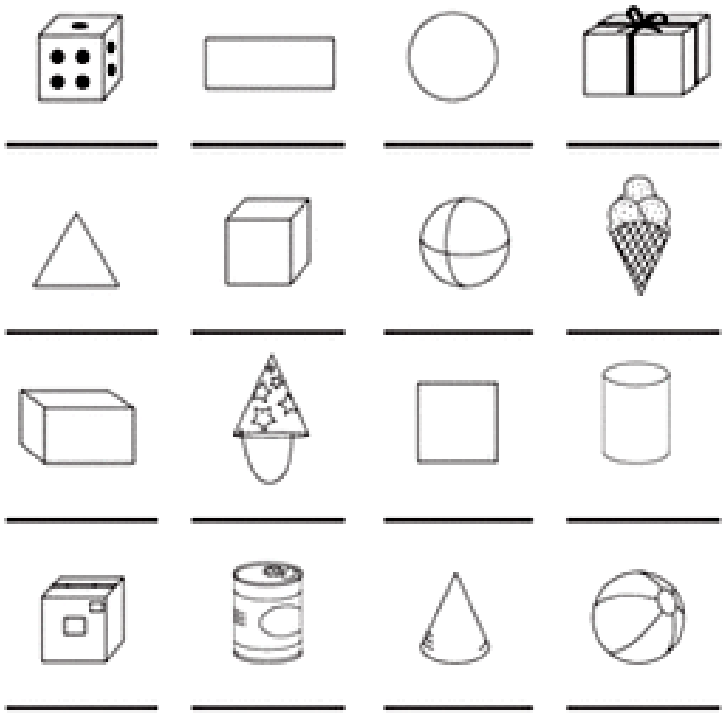

Name the shapes below.

Q.10

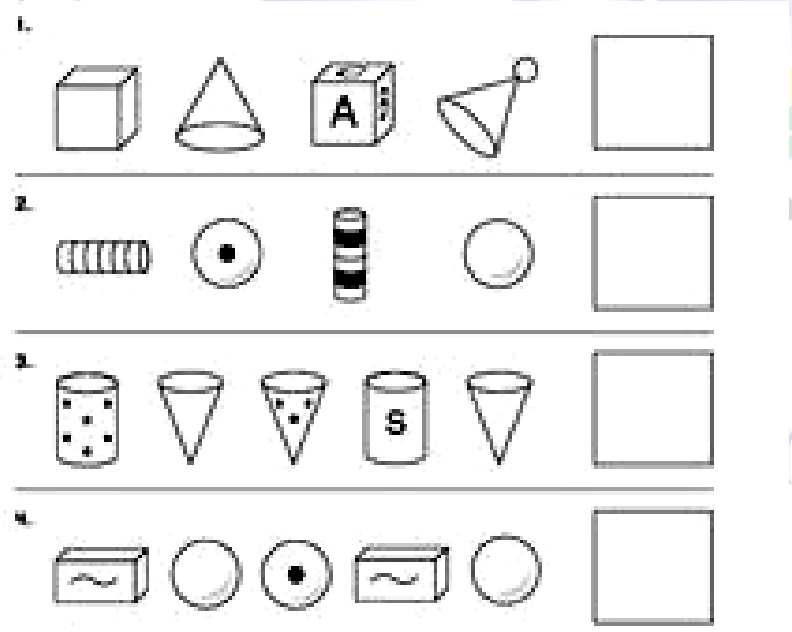

Draw the next shape and complete the pattern.